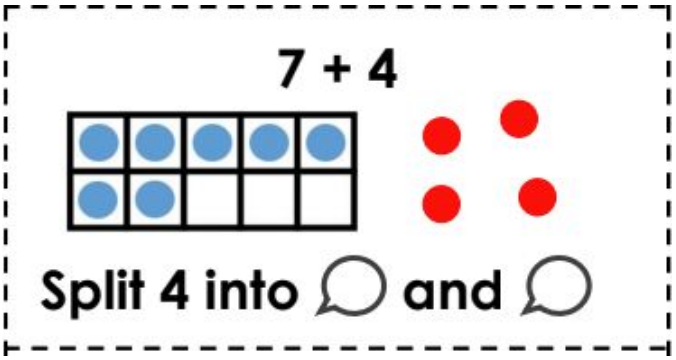

1.

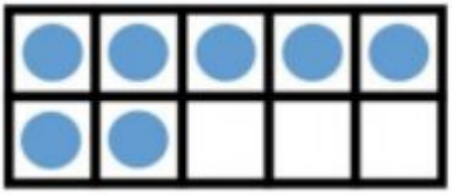

We need to fill the Ten Frame first

2. It already has 7. What two parts will I need to split the number 4 to fill the Ten Frame?

3.

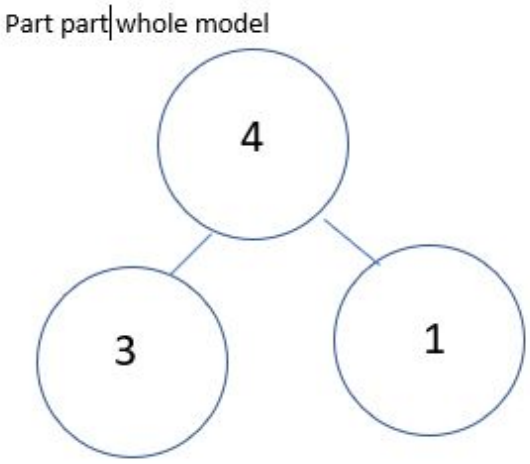

Answer is

4.

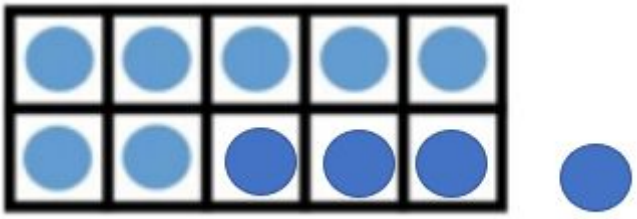

So the Ten Frame becomes:

5. 10 + 1 = 11 (7 + 4 = 11)