Half term research project

Next half term we are still focusing on Africa, so your task is to complete a research project about an African country.

Task 1: To identify the countries in Africa. Look at the sheet s and decide which challenge you want to do. Use an atlas/computer to help you research the country names

Task 2 : To choose an African country to focus on and research about it.

You can show what you have found out about that country by:

- Completing the attached fact sheet about it
- Creating a poster about it with relevant facts. Take a photo of the poster and upload it onto google classroom and also bring it in to school when you get back
- Create a powerpoint about it and upload it on to Google Classroom
- You must complete both tasks

Challenge: Can you create a true/false quiz to test a member of the family/peer about the location of the African countries?

Morocco is west of Algeria and north east of Western Sahara.	Lesotho is a country within the east of South Africa. It is south of Zimbabwe.	Tanzania is south west of Kenya.
True/false?	**True/false?**	**True/false?**

Use the template 1A provided to help you

Task 1-

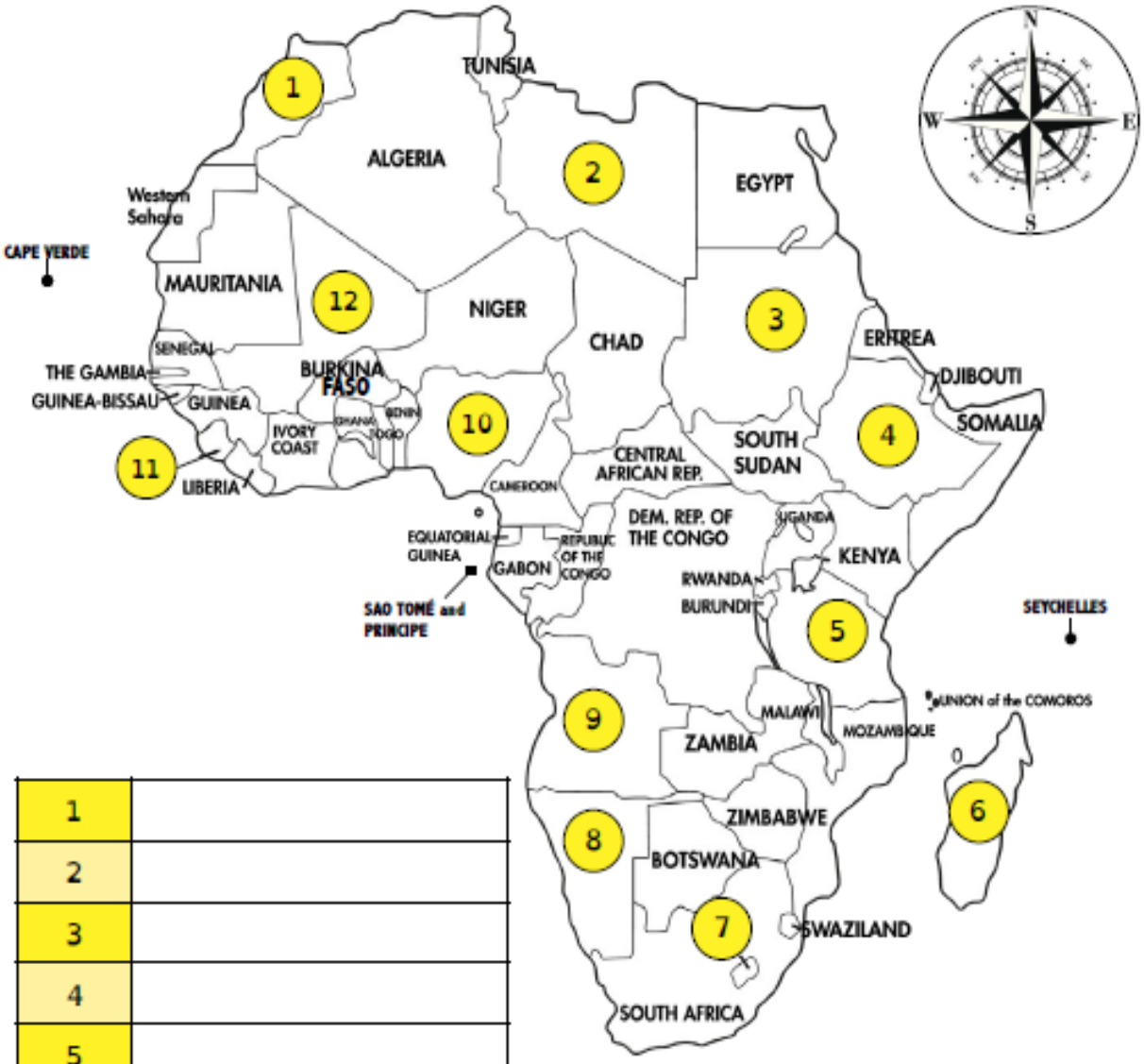

challenge 1

1	
2	
3	
4	
5	
6	
7	
8	
9	
10	
11	
12	

Task 1-

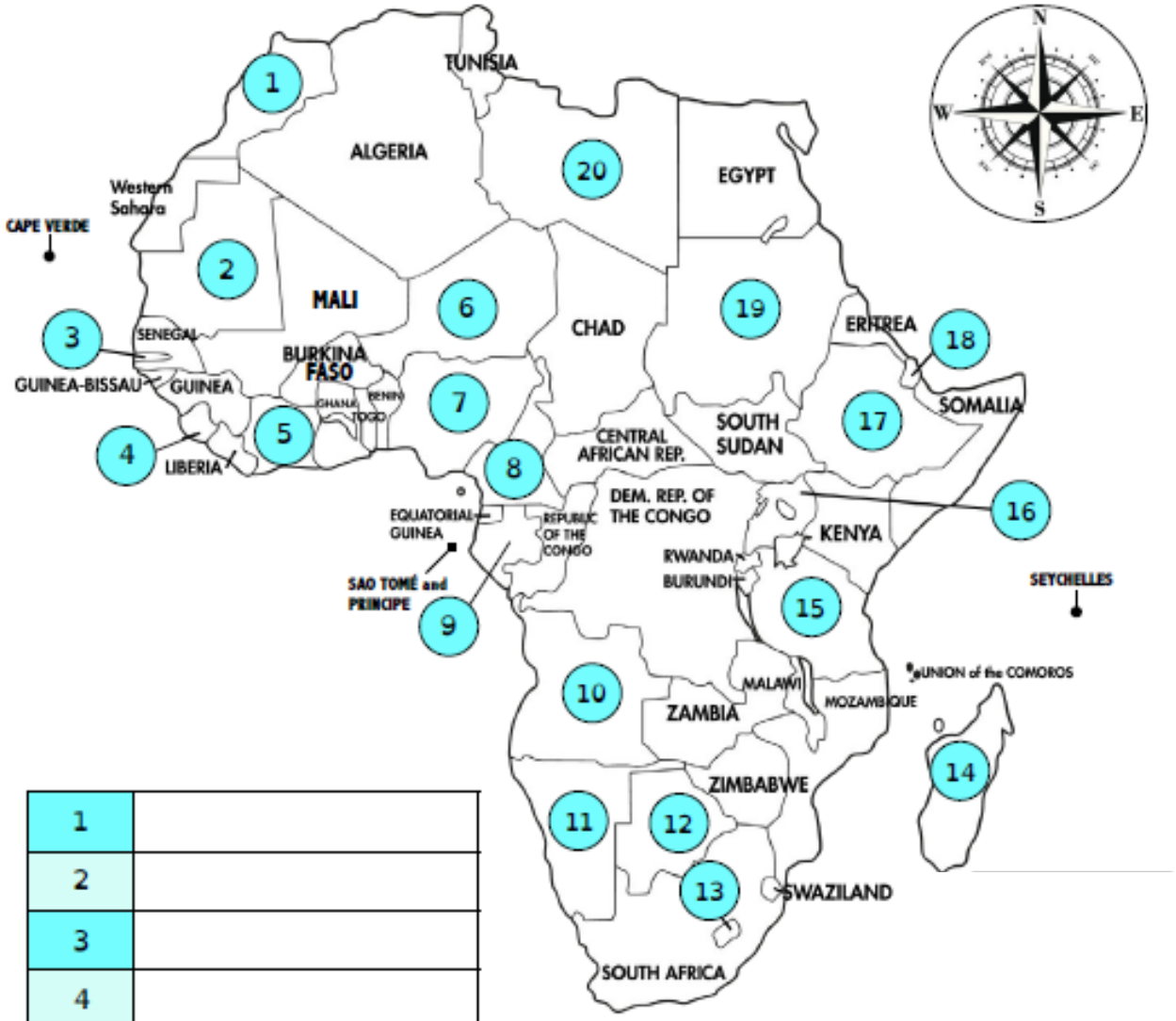

challenge 2

1	
2	
3	
4	
5	
6	
7	
8	
9	
10	
11	
12	

13	
14	
15	
16	
17	
18	
19	
20	

Task 1-

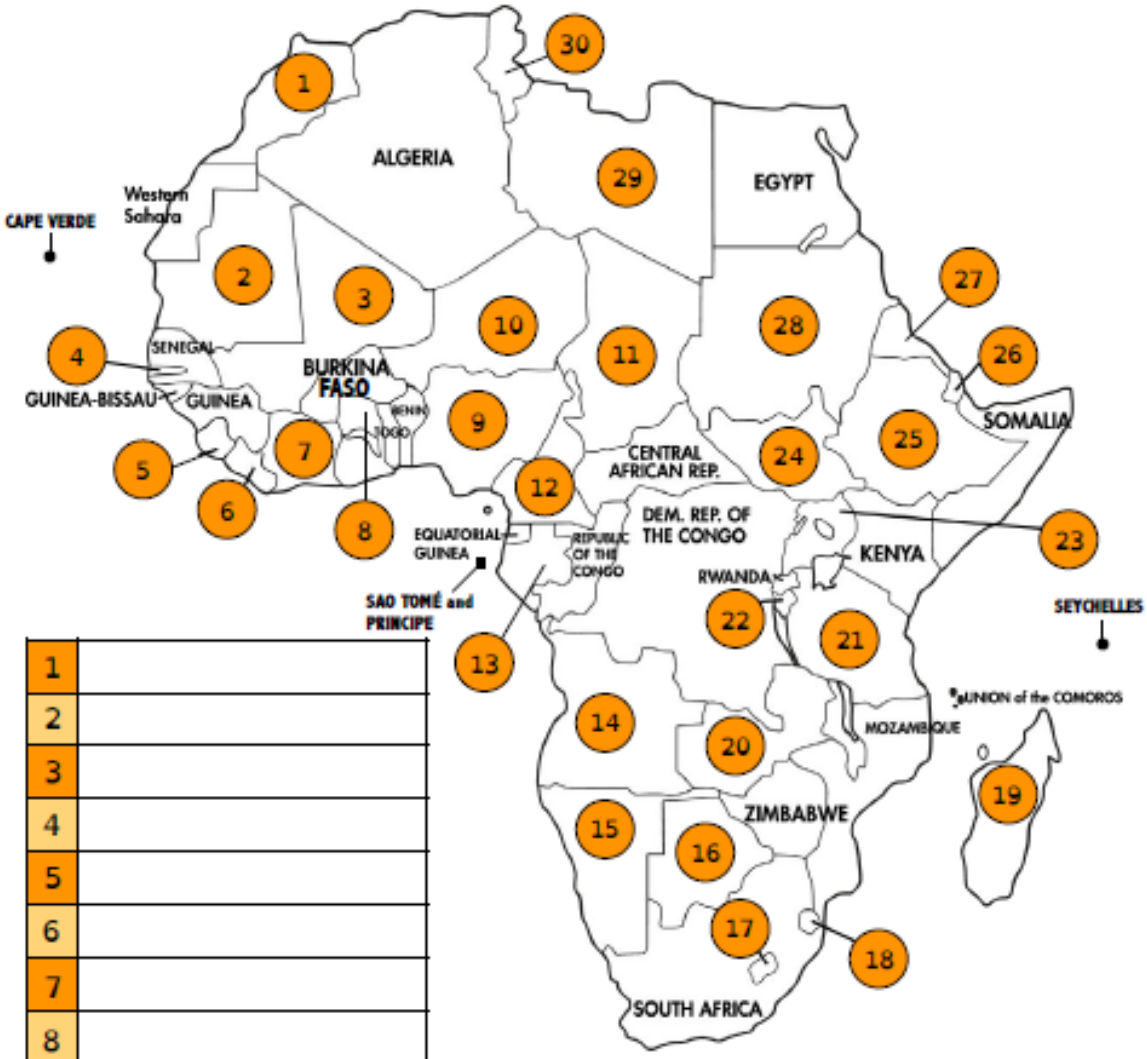

challenge 3

1					
2					
3					
4					
5					
6					
7					
8					
9		19			
10		20			
11		21			
12		22			
13		23			
14		24			
15		25			
16		26			
17		27		29	
18		28		30	

Task 2

African Country Research

Using non-fiction books and the Internet, research an African country of your choice and complete the table below.

Country Name:	**Capital City:**
Location of Country (colour in to highlight): 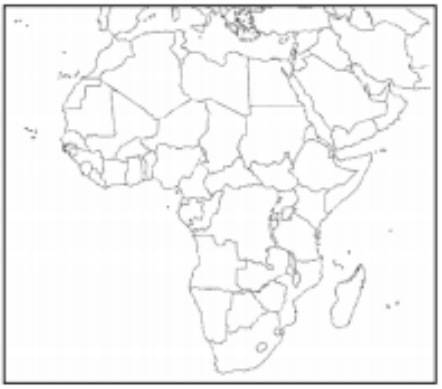	Flag of Country:
Language(s) Spoken: Example Phrases:	Bordering Countries/Seas:
Famous Landmarks:	Famous People:
Population:	Area:
Popular Food:	Popular Activities/Sports:
Head of State: National Anthem:	Any Other Interesting Facts:

Challenge:

Exploring Africa — Quiz Template 1A

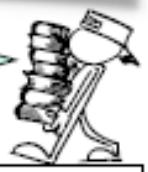

Create a true or false quiz about the location of some African countries to test a partner.
You might have questions like, 'Tanzania is east of Uganda. True or false?'

1) ☐ True ☐ False

2) ☐ True ☐ False

3) ☐ True ☐ False

4) ☐ True ☐ False

5) ☐ True ☐ False

6) ☐ True ☐ False

7) ☐ True ☐ False

8) ☐ True ☐ False

9) ☐ True ☐ False

10) ☐ True ☐ False

11) ☐ True ☐ False

12) ☐ True ☐ False